TRƯỜNG ĐH SƯ PHẠM KỸ THUẬT VINH
KHOA ĐIỆN - ĐIỆN TỬ

ĐÁP ÁN ĐỀ THI KẾT THÚC HỌC PHẦN

Học kỳ: I Năm học: 2024-2025

Học phần: Điều khiển lập trình PLC

Mã HP: 3DN105DC

Trình độ: Đại học

Thời gian: 90 phút

ĐỀ SỐ 1

Câu	Ý	Nội dung	Điểm
1		Vẽ giản đồ biểu diễn sự thay đổi của các tín hiệu ra Q, CV. Biết rằng giá trị đặt PV = 3 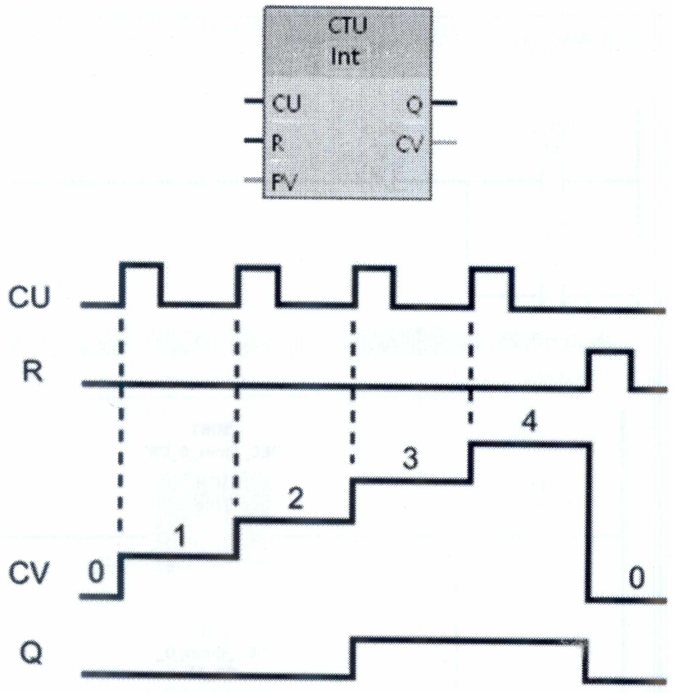	3.0
2			3.0
		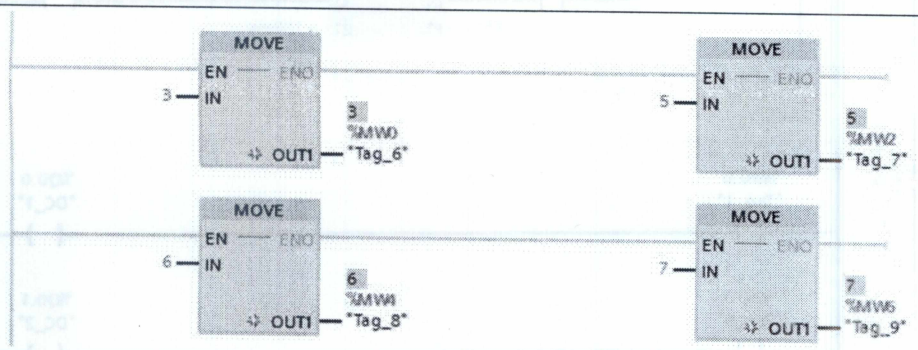	

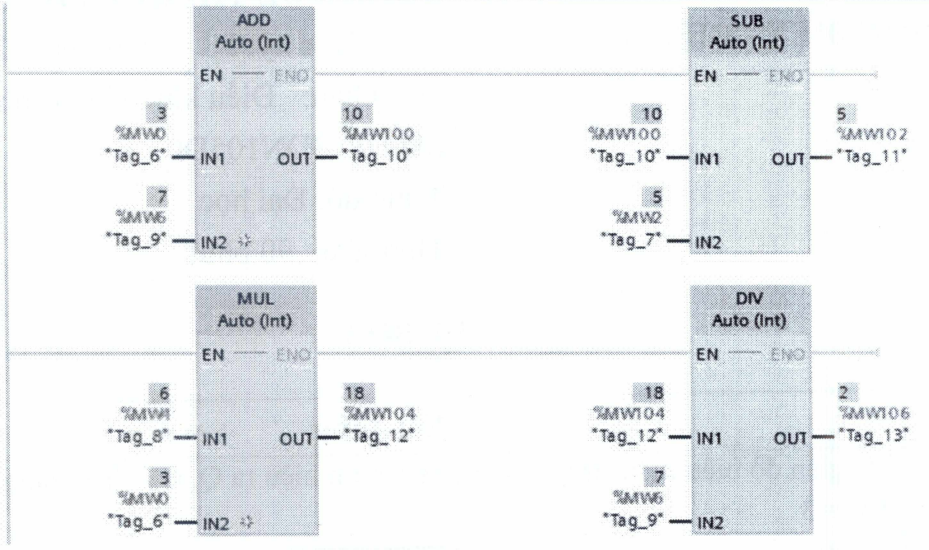

3 — **4.0**

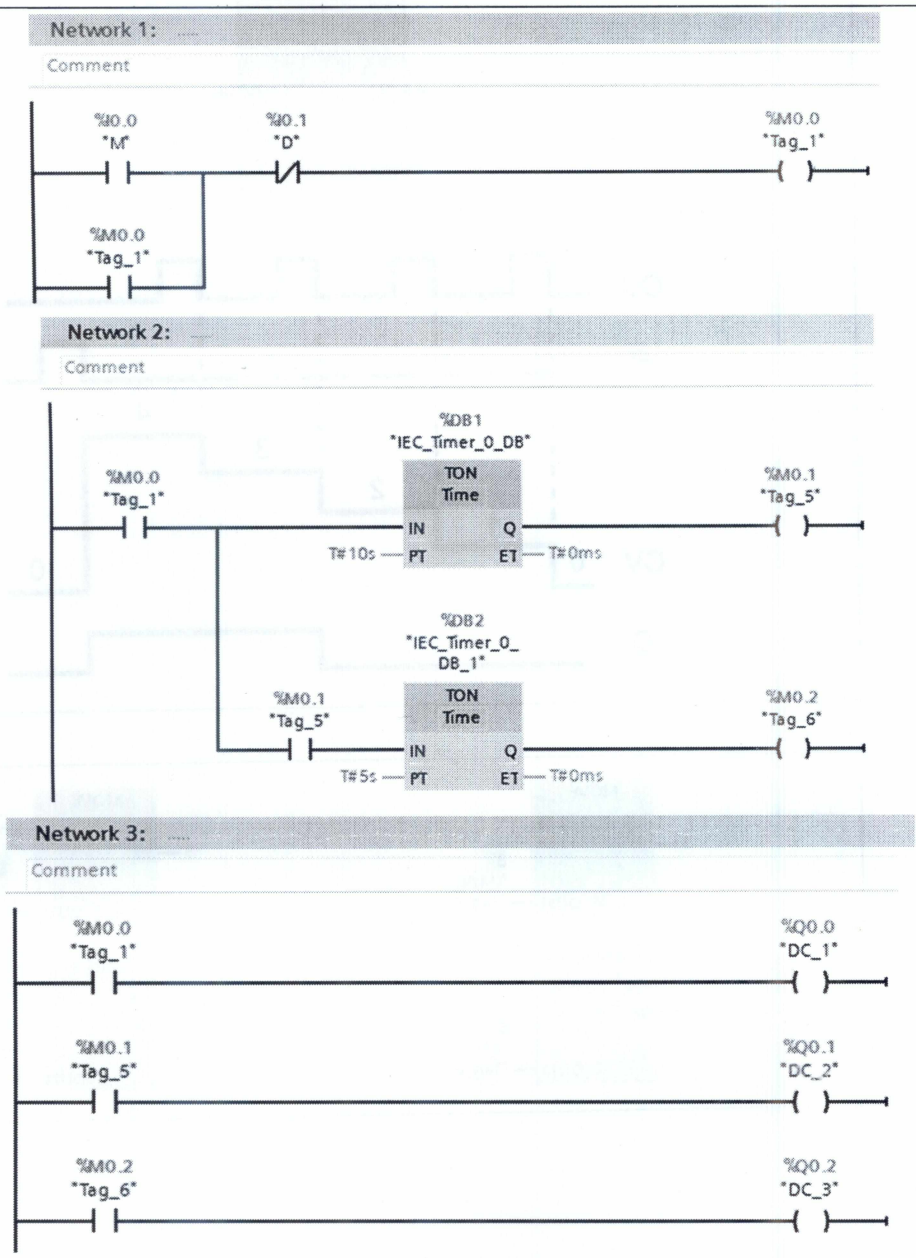

Tổng điểm	**10.0**